Assessment

Module 1: Watersheds

1.

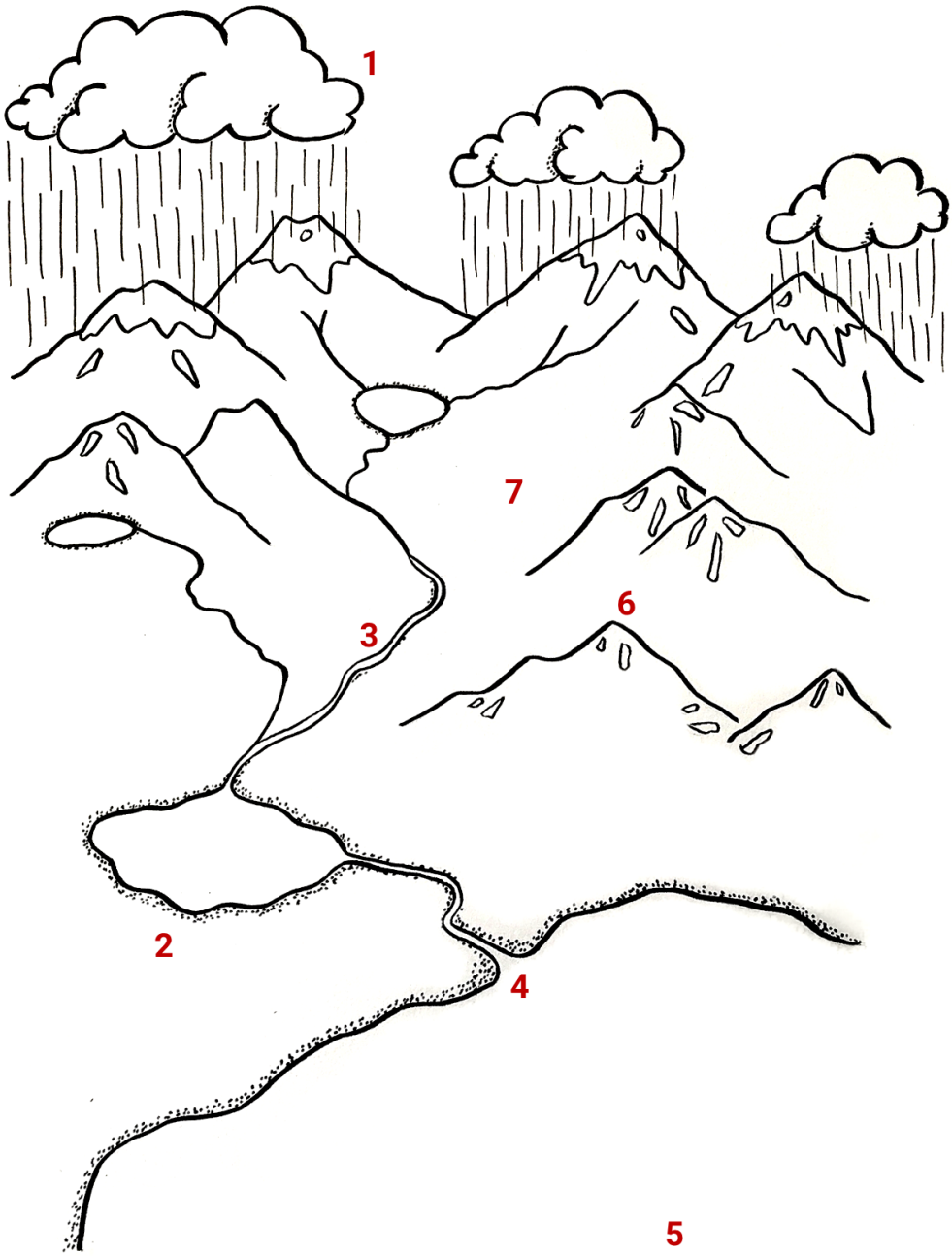

This diagram shows a watershed. Fill in the blank space next to each number with the correct word from the word bank. Each word will be used once.

Word Bank:

river

precipitation

lake

estuary

valley

peak

ocean

Michelle Harris, BLM

2. Which diagram correctly shows the direction rainwater and snow melt flow through a watershed? Choose **A** or **B**.

A.

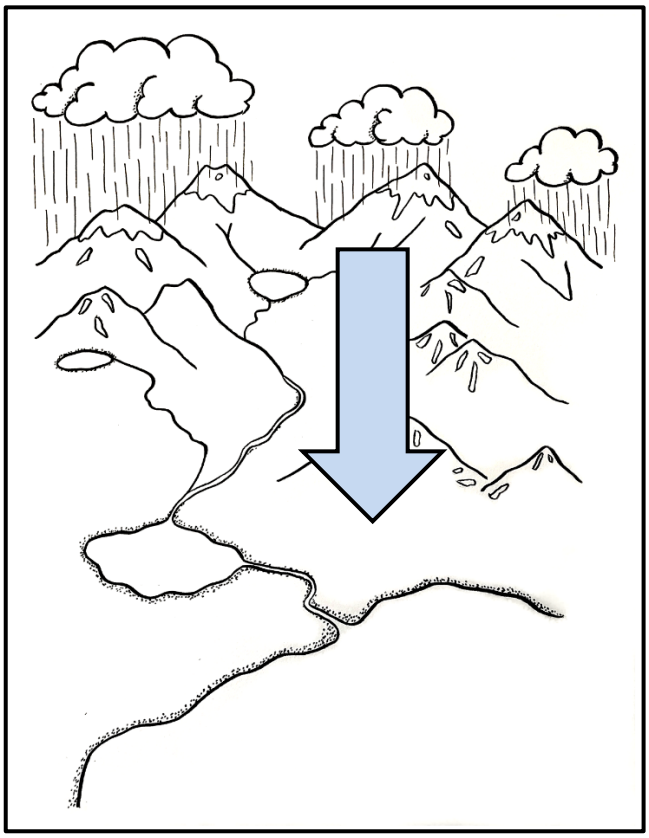

B.

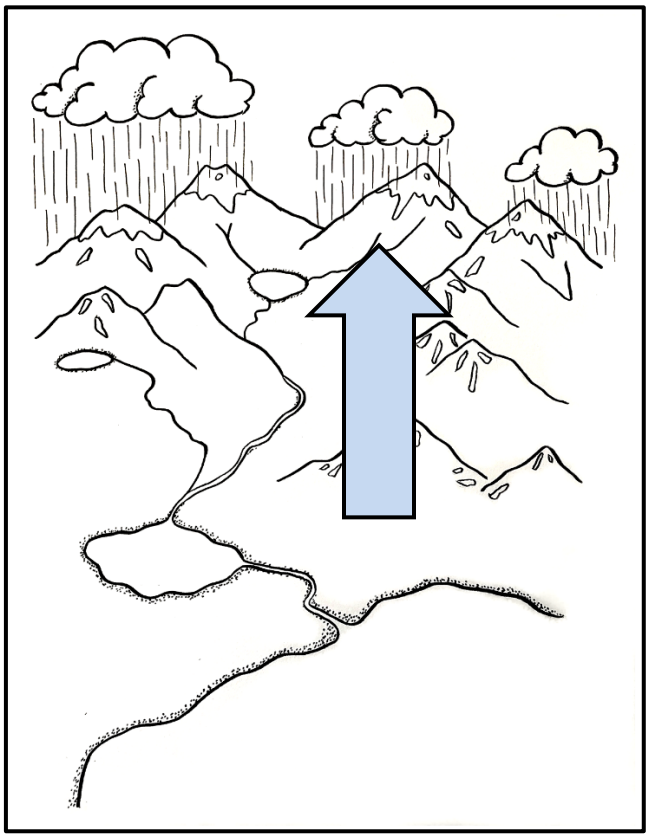

Michelle Harris, BLM

Answer:

3.

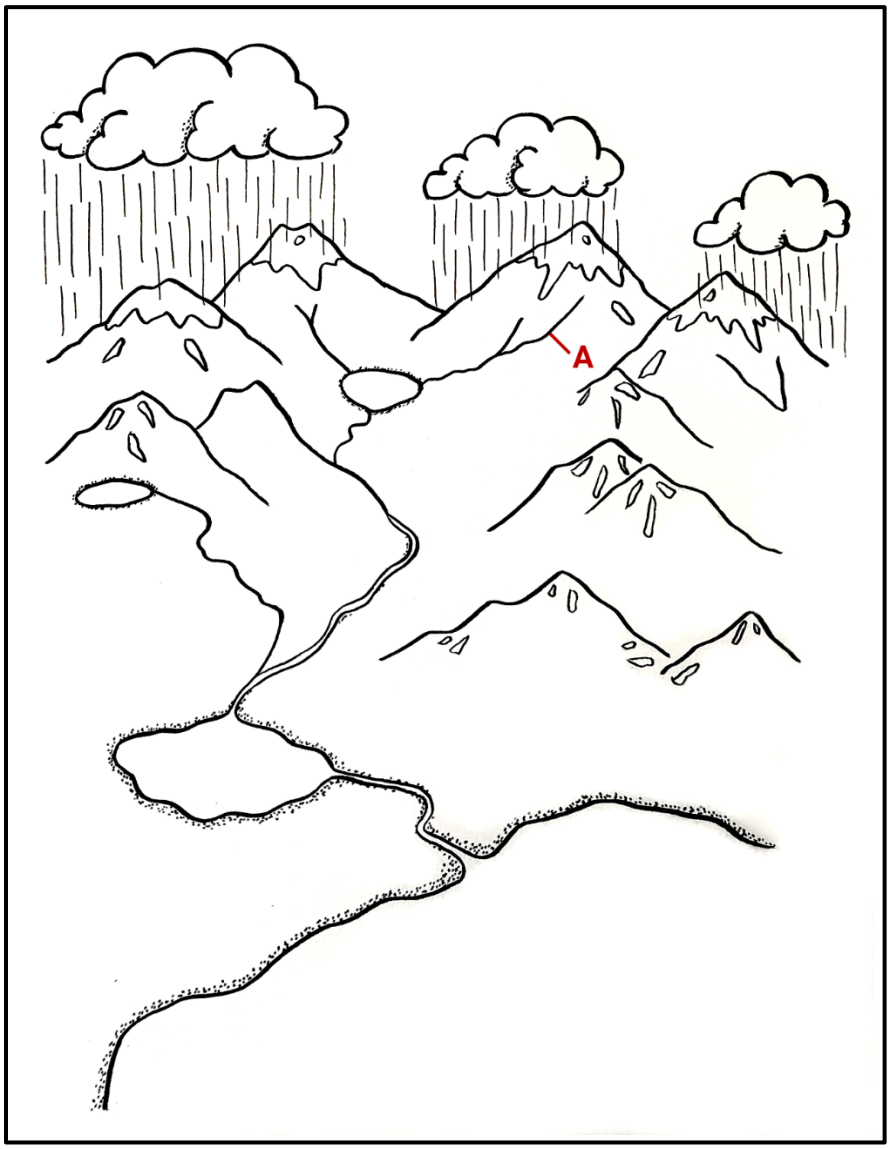

Malia built a small boat out of sticks. She put the boat in a headwater creek (point **A** on the diagram). Where do you think the boat will go? Describe the boat's journey through the watershed.

Michelle Harris, BLM

Answer:

4. Explain how erosion moves sediment from the mountains to the ocean.

   Answer: